MathRiders®
POTĘGA MATEMATYKI

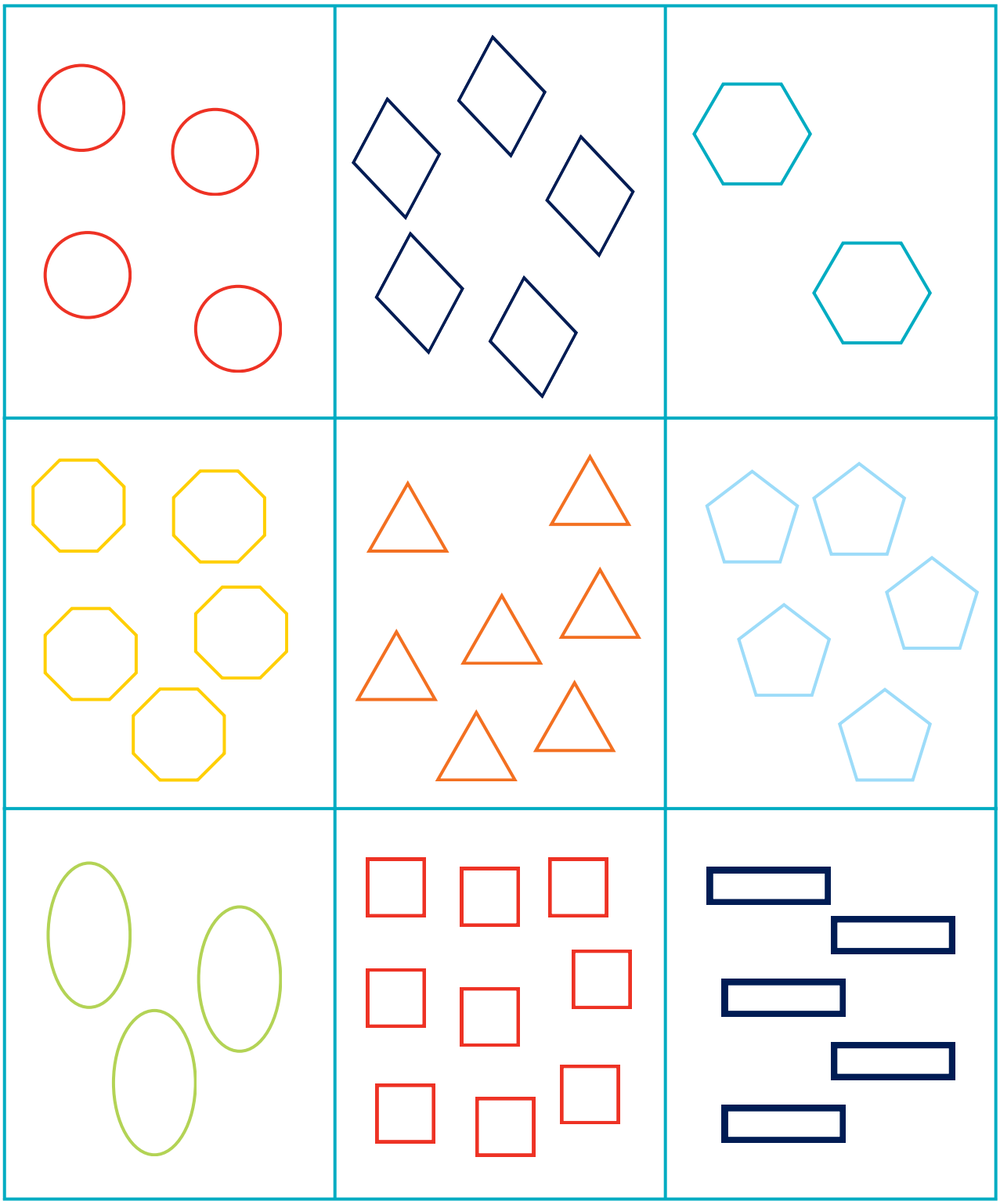

Policz przedmioty w zbiorach i wpisz pod każdym właściwą liczbę. Następnie pokoloruj na zielono wszystkie te zbiory, które mają 5 przedmiotów.

MathRiders®
POTĘGA MATEMATYKI

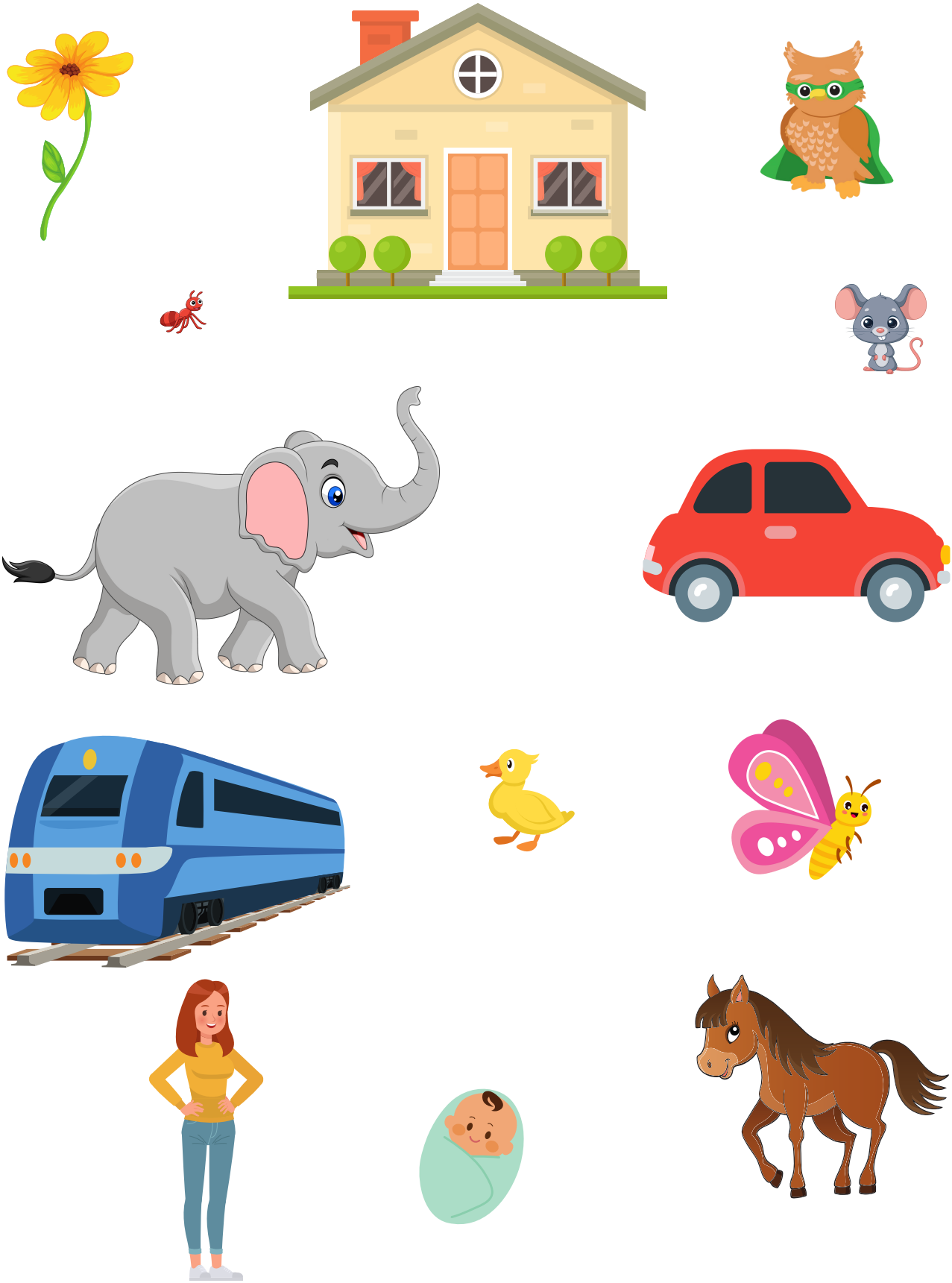

Zakreśl w kółko ciężkie przedmioty, a obok lekkich postaw X.

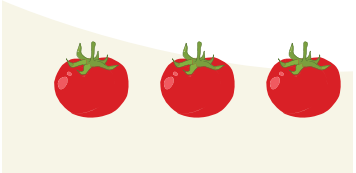

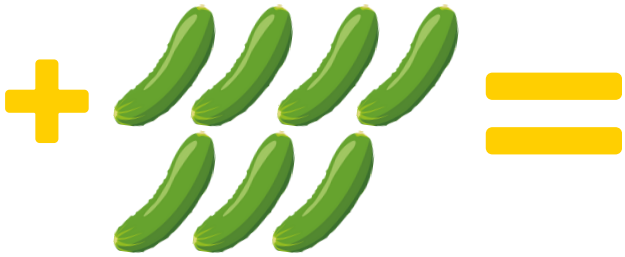

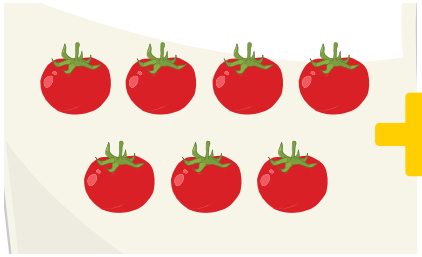

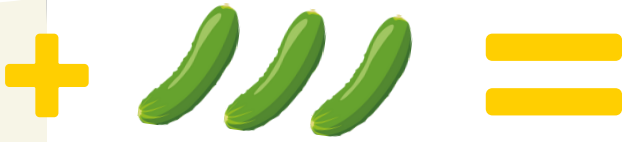

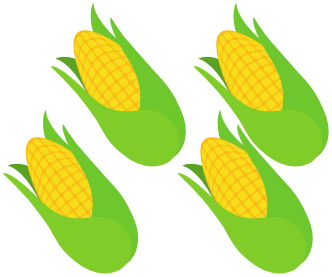

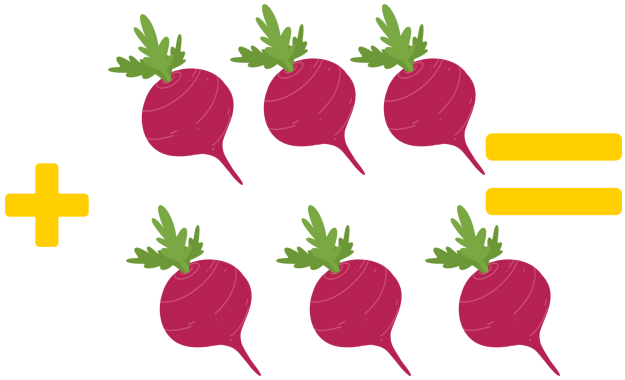

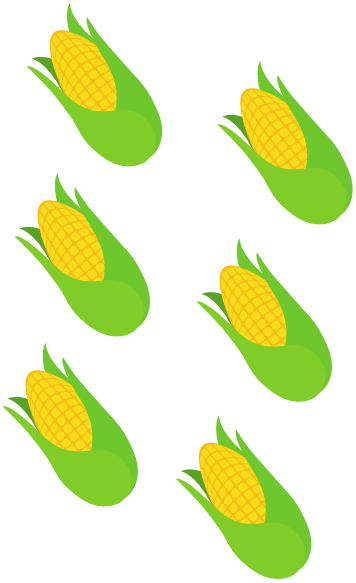

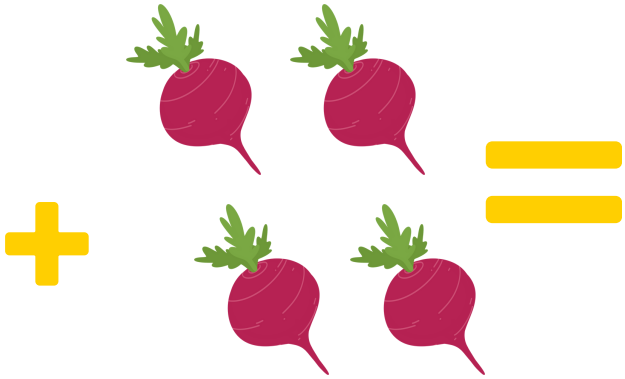

Liczymy warzywa.

MathRiders®
POTĘGA MATEMATYKI

MathRiders®
POTĘGA MATEMATYKI

Znajdź monety na następnej stronie odpowiadające wartości poniższych przedmiotów i przyklej je przy właściwym obrazku.

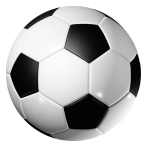 9zł	
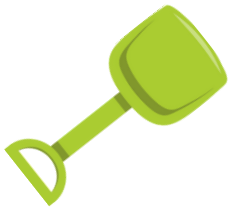 3zł	
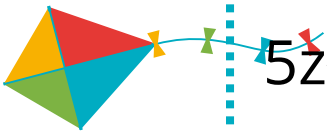 5zł	
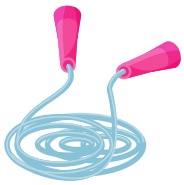 8zł	
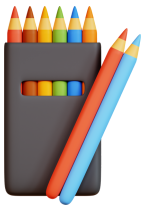 4zł	
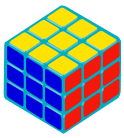 14zł	
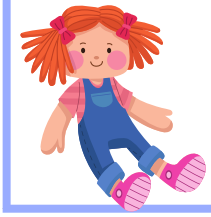 10zł	

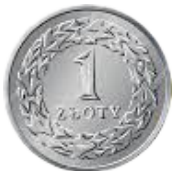	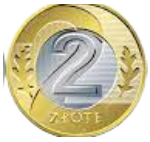	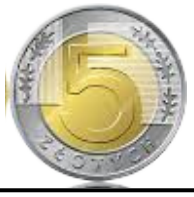	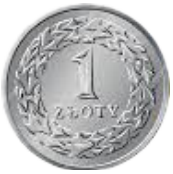
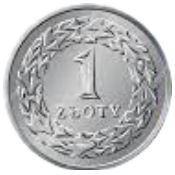	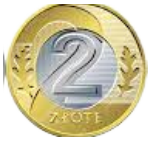	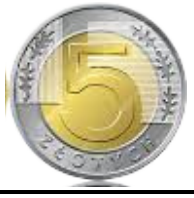	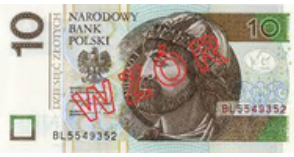
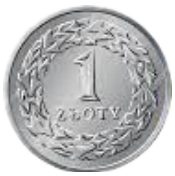	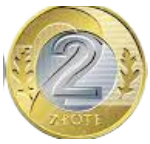	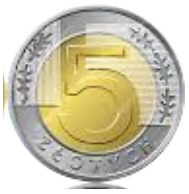	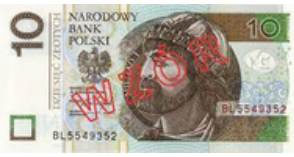
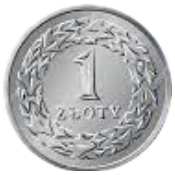	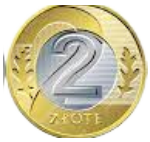	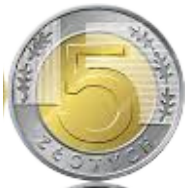	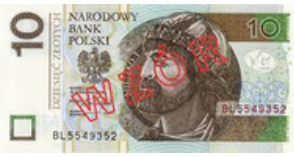
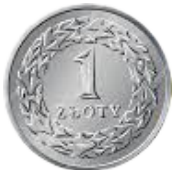	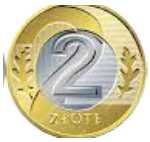	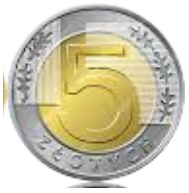	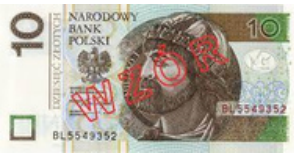
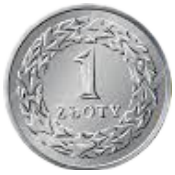	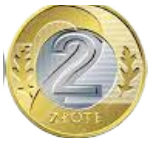	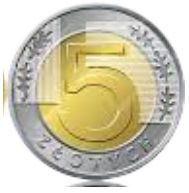	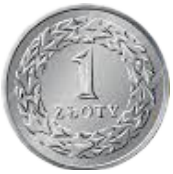
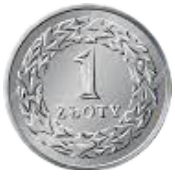	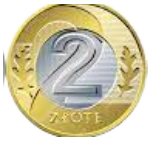	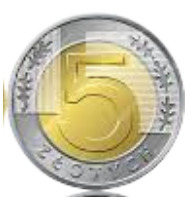	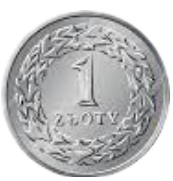
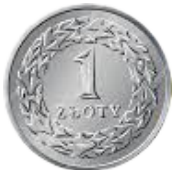	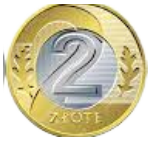	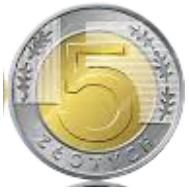	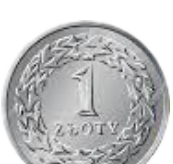
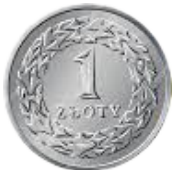	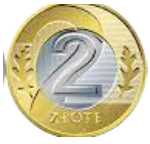	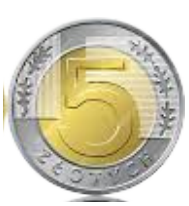	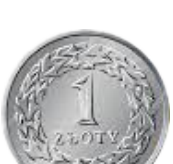

MathRiders®
POTĘGA MATEMATYKI

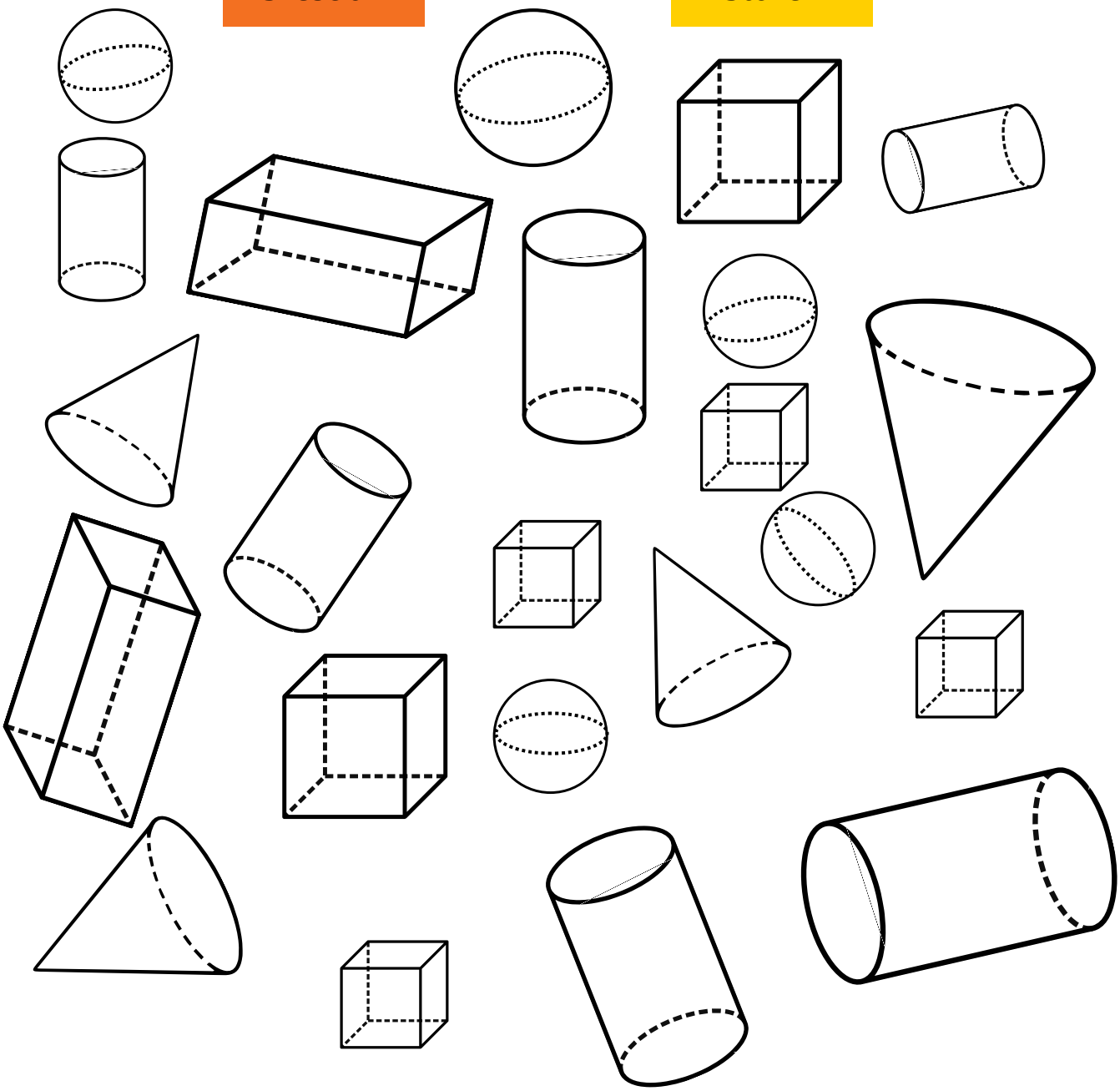

Oznacz bryły kolorami według instrukcji. Następnie policz kształty.

Walec

Prostopadłościan

Kula

Sześcian

Stożek

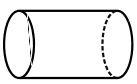	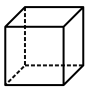	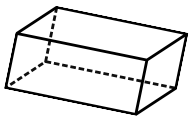	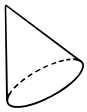	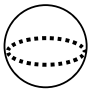

DYPLOM

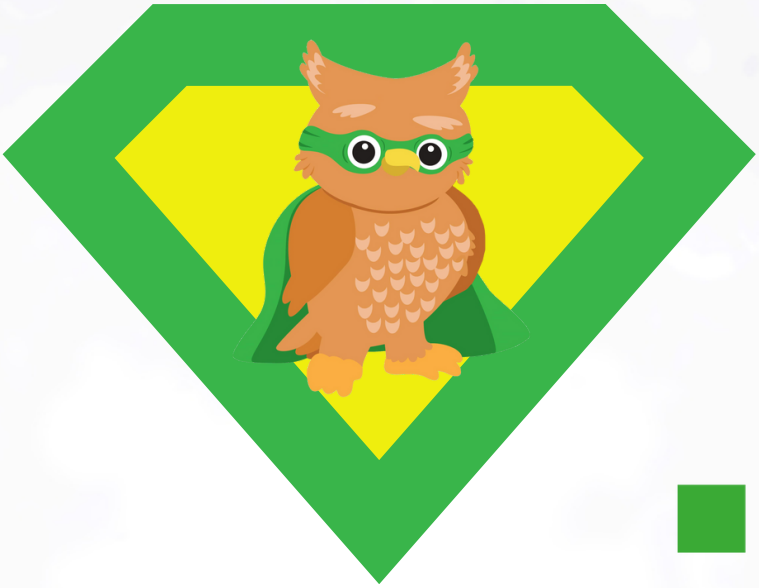

MATEMATYCZNEGO SUPER BOHATERA

otrzymuje

_____

_____
DATA

MathRiders®
POTĘGA MATEMATYKI

_____
PODPIS